Rectangular shapes - area and perimeter

Grade 4 Geometry Worksheet

Find the perimeter and area of each rectangular shape.

1.

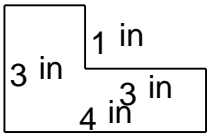

2.

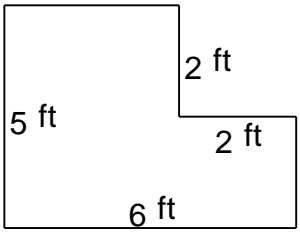

3.

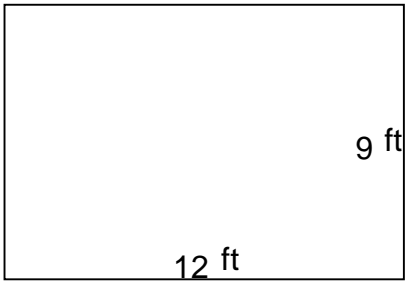

4.

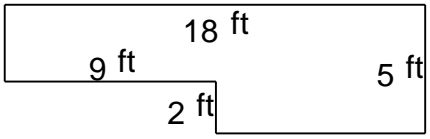

5.

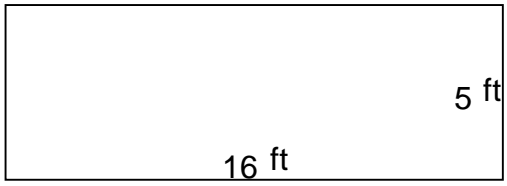

6.

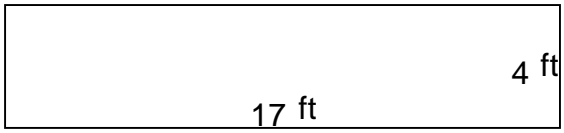

7.

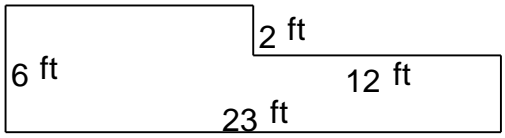

8.

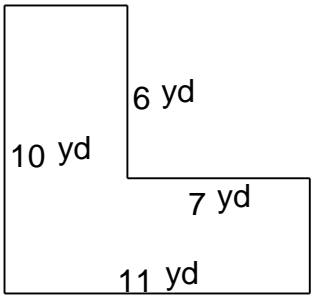

© www.k5learning.com

Rectangular shapes - area and perimeter

Grade 4 Geometry Worksheet

Find the perimeter and area of each rectangular shape.

1.

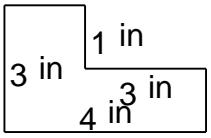

P = 14 in A = 9 in²

2.

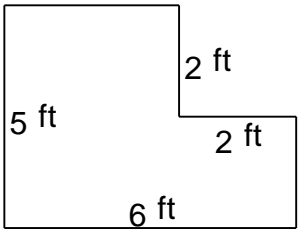

P = 22 ft A = 26 ft²

3.

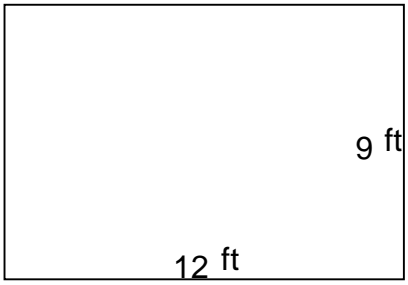

P = 42 ft A = 108 ft²

4.

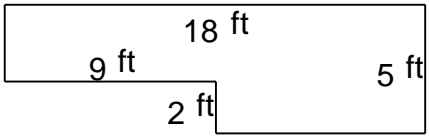

P = 46 ft A = 72 ft²

5.

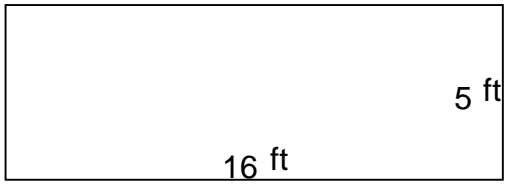

P = 42 ft A = 80 ft²

6.

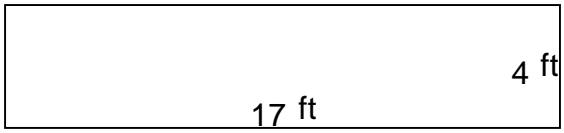

P = 42 ft A = 68 ft²

7.

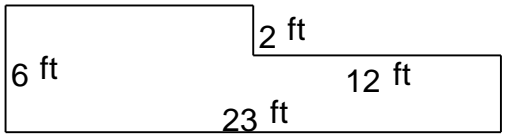

P = 58 ft A = 114 ft²

8.

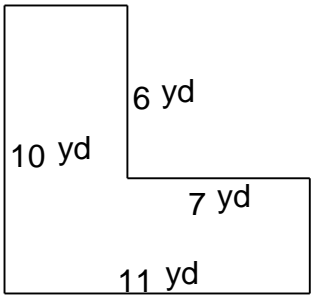

P = 42 yd A = 68 yd²

© www.k5learning.com